PS #3	K.T.Ü. MINING ENGINEERING ENGINEERING MECHANIS PROBLEM SET #3

1

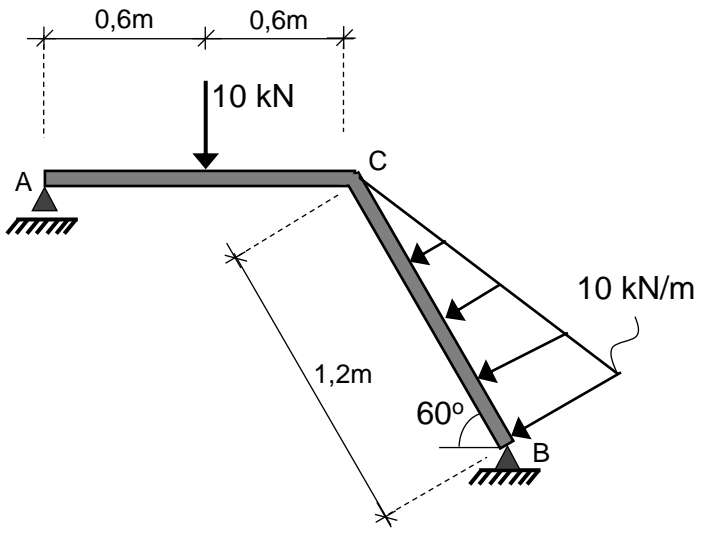

Find the support reactions of the given structural system.

2

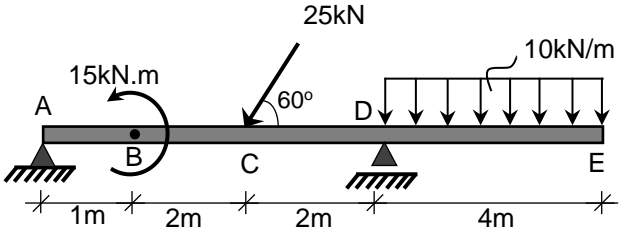

Find the support reactions of the given structural system.

3

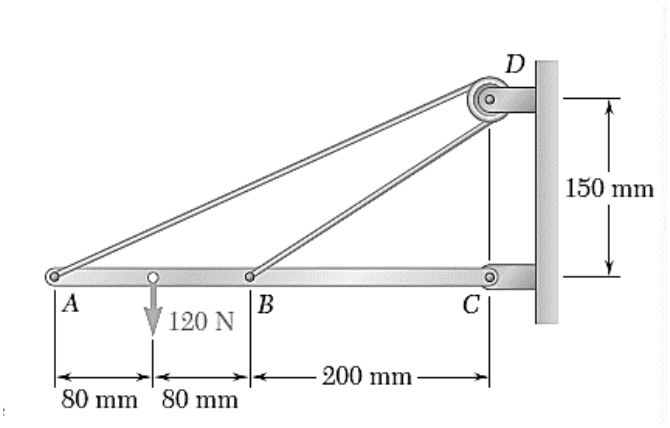

Find the support reactions and the force of the cable ADB of the given structural system.

4

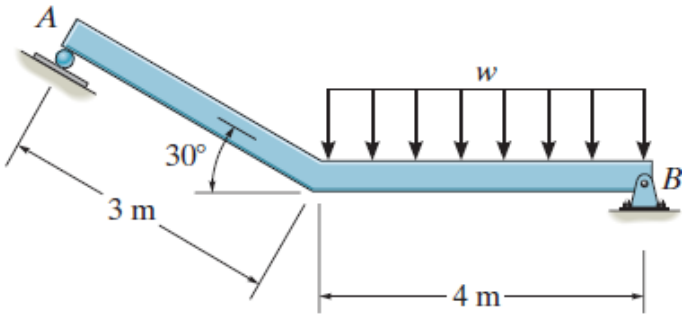

If the roller support at A and the pin support at B can carry a maximum of 4 kN and 8 kN respectively, then find the maximum value of the w load in kN/m

5

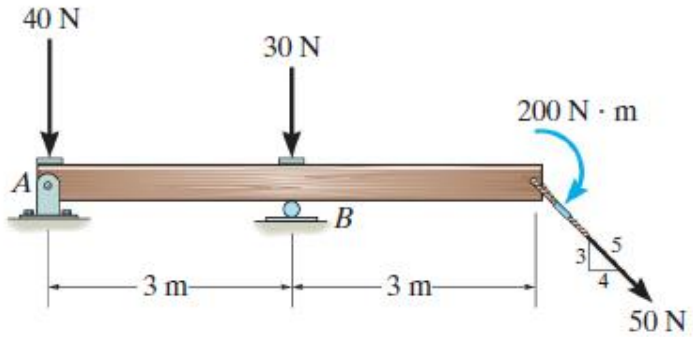

Find the support reactions of the given structural system.

6

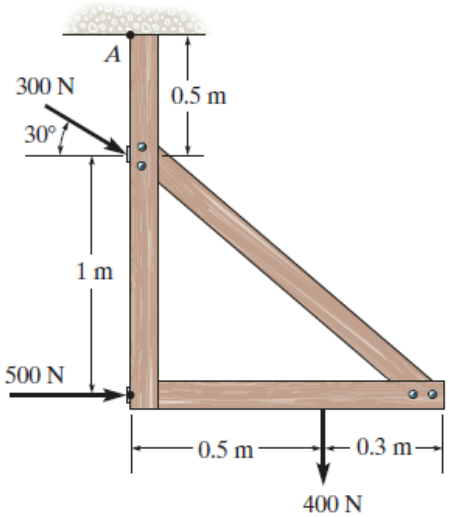

Find the support reactions of the given structural system.

7

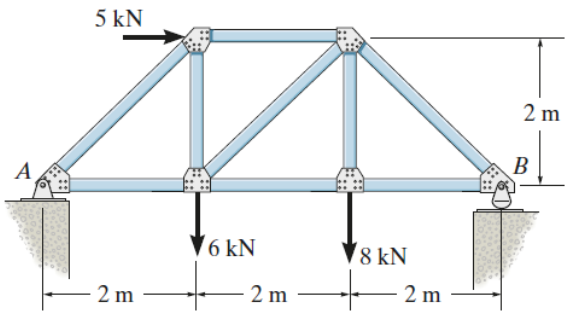

Find the support reactions of the given structural system.

8

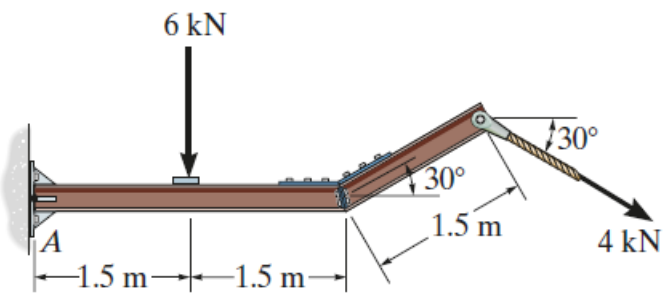

Find the support reactions of the given structural system.

9

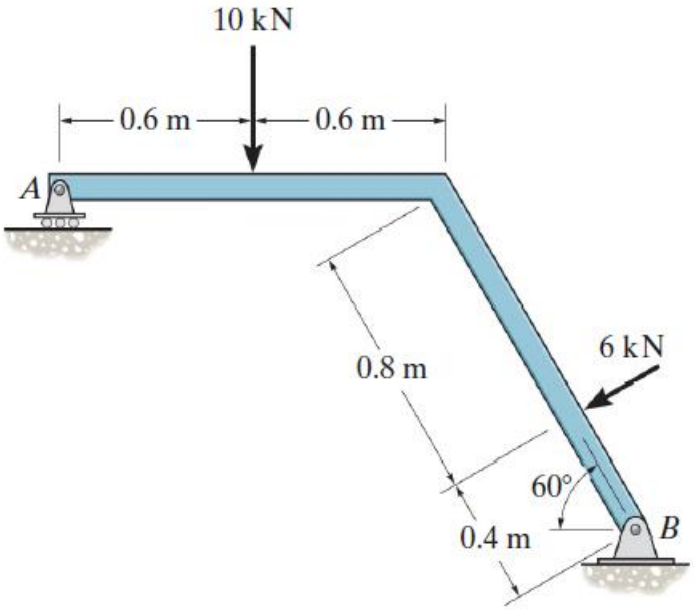

Find the support reactions of the given structural system.

10

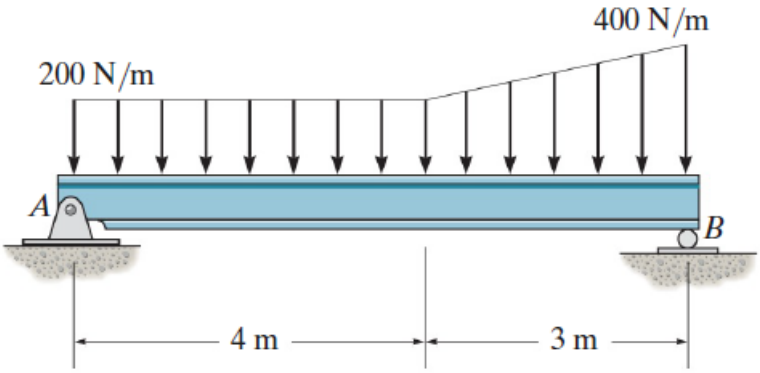

Find the support reactions of the given structural system.